Exam 2 – In-Class Component
Math 2423, 3/24/21

Instructions: Your written solutions to problems on this test are to be scanned into a pdf file and submitted via Canvas at the end of the class period. As cover sheet you will need to attach the signed integrity statement which has already been provided for you.

Use your own paper to write up solutions, and clearly label each problem number. Answers should be written in simplified form as appropriate. To get full credit on your work you must clearly indicate the thought processes that you have used to solve each problem. Please draw robust sketches with all prominent features clearly labeled for each problem which requires it.

PROBLEM 1. *(25 points)* Let $\mathcal{R}$ be the region in the first quadrant bounded by the curve $y = \ln(x)$ and the lines $y = 0$, $x = 1$ and $x = e$. Let $\mathcal{S}$ be the solid obtained by rotating $\mathcal{R}$ around the x-axis.

(a) Draw a robust picture of the region $\mathcal{R}$ with all curves and the coordinates of any important points clearly labeled.

(b) Express the area of $\mathcal{R}$ as an integral with respect to x.

(c) Express the area of $\mathcal{R}$ as an integral with respect to y.

(d) Express the volume of $\mathcal{S}$ as an integral using the washer method.

(e) Express the volume of $\mathcal{S}$ as an integral using the shell method.

PLEASE NOTE: Do NOT actually calculate any of the integrals in this problem.

PROBLEM 2. *(25 points)* Let $f(x) = x^2 e^x$.

(a) Find all of the critical numbers for $f(x)$.

(b) Determine the intervals on which $f(x)$ is increasing and decreasing.

(c) Give the coordinates for any points in the plane where $f(x)$ has a local extreme point and indicate which are maximums and which are minimums.

(d) Does $f(x)$ have an inverse function? To receive credit you must write a sentence or two which explains your answer.

PROBLEM 3. *(25 points)* Determine the integrals

(a) $\displaystyle\int e^{2x+1}\,dx$

(b) $\displaystyle\int \frac{1}{2x+1}\,dx$

(c) $\displaystyle\int \frac{(\ln(x))^3}{x}\,dx$

(d) $\displaystyle\int_0^{\pi/2} \cos(x)\exp(\sin(x))\,dx$

PROBLEM 4. *(25 points)* Find the derivative $f'(x)$ for each function $f(x)$:

(a) $f(x) = e^{2x+1}$

(b) $f(x) = \dfrac{1}{2x+1}$

(c) $f(x) = \sin(x)\ln(x)$

(d) $f(x) = x^{\sin(x)}$

PROBLEM 1. *(25 points)* Let $\mathcal{R}$ be the region in the first quadrant bounded by the curve $y = \ln(x)$ and the lines $y = 0$, $x = 1$ and $x = e$. Let $\mathcal{S}$ be the solid obtained by rotating $\mathcal{R}$ around the x-axis.

(a) Draw a robust picture of the region $\mathcal{R}$ with all curves and the coordinates of any important points clearly labeled.

(b) Express the area of $\mathcal{R}$ as an integral with respect to x.

(c) Express the area of $\mathcal{R}$ as an integral with respect to y.

(d) Express the volume of $\mathcal{S}$ as an integral using the washer method.

(e) Express the volume of $\mathcal{S}$ as an integral using the shell method.

$\ln(e) = 1$
$\ln(1) = 0$

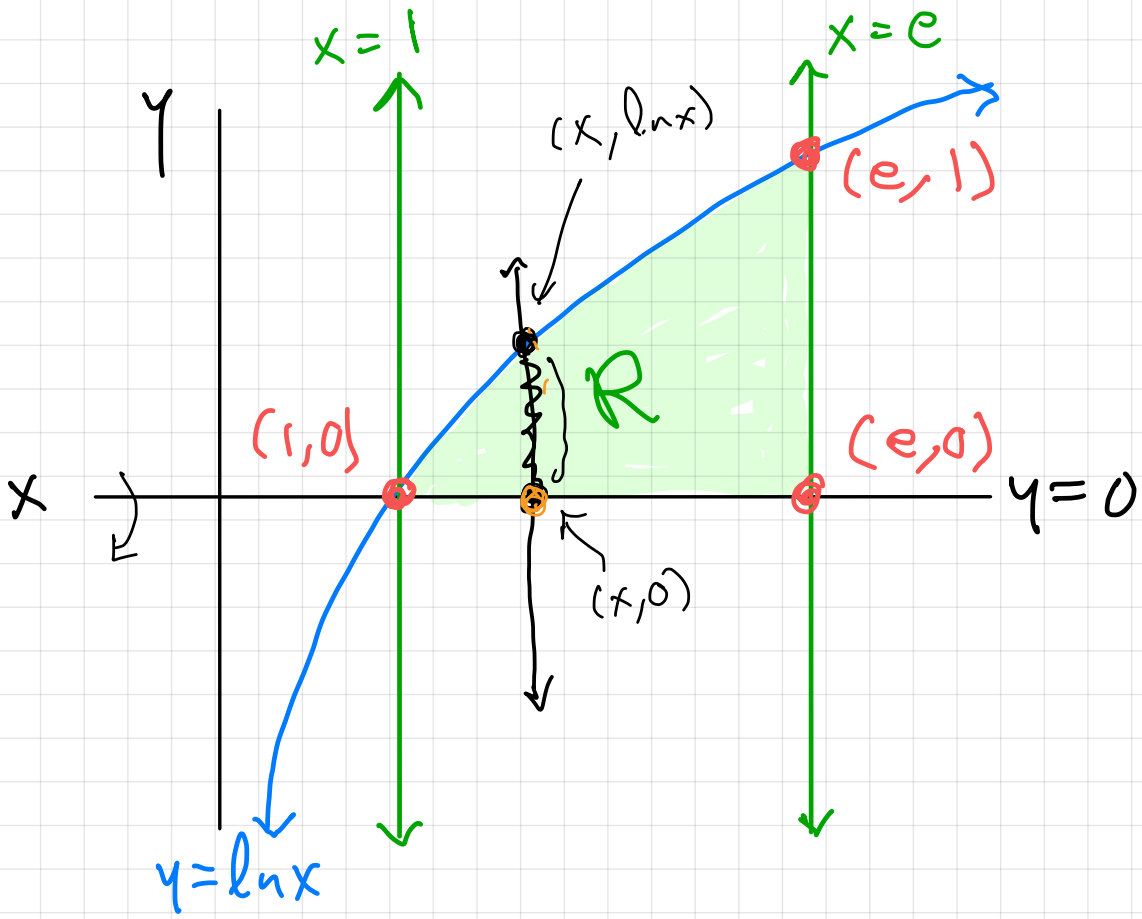

For (b) and (d): The length of the (vertical) slice of $\mathcal{R}$ thru $(x, 0)$ is $\ln(x) - 0 = \ln(x)$ for $1 \le x \le e$.

(b) $\text{area}(\mathcal{R}) = \int_1^e \ln(x)\,dx$

(d) $\text{volume}(\mathcal{S}) = \int_1^e \pi(\ln(x))^2\,dx$

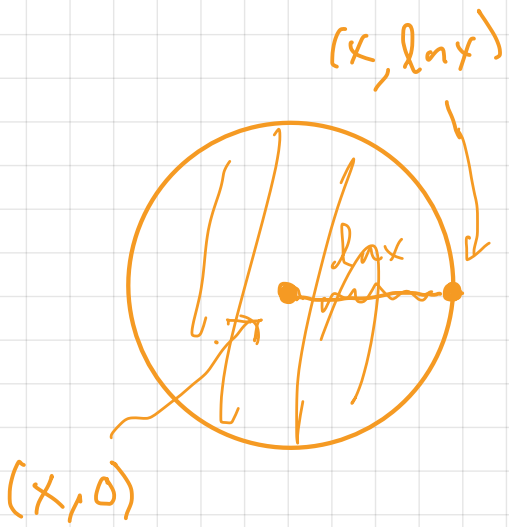

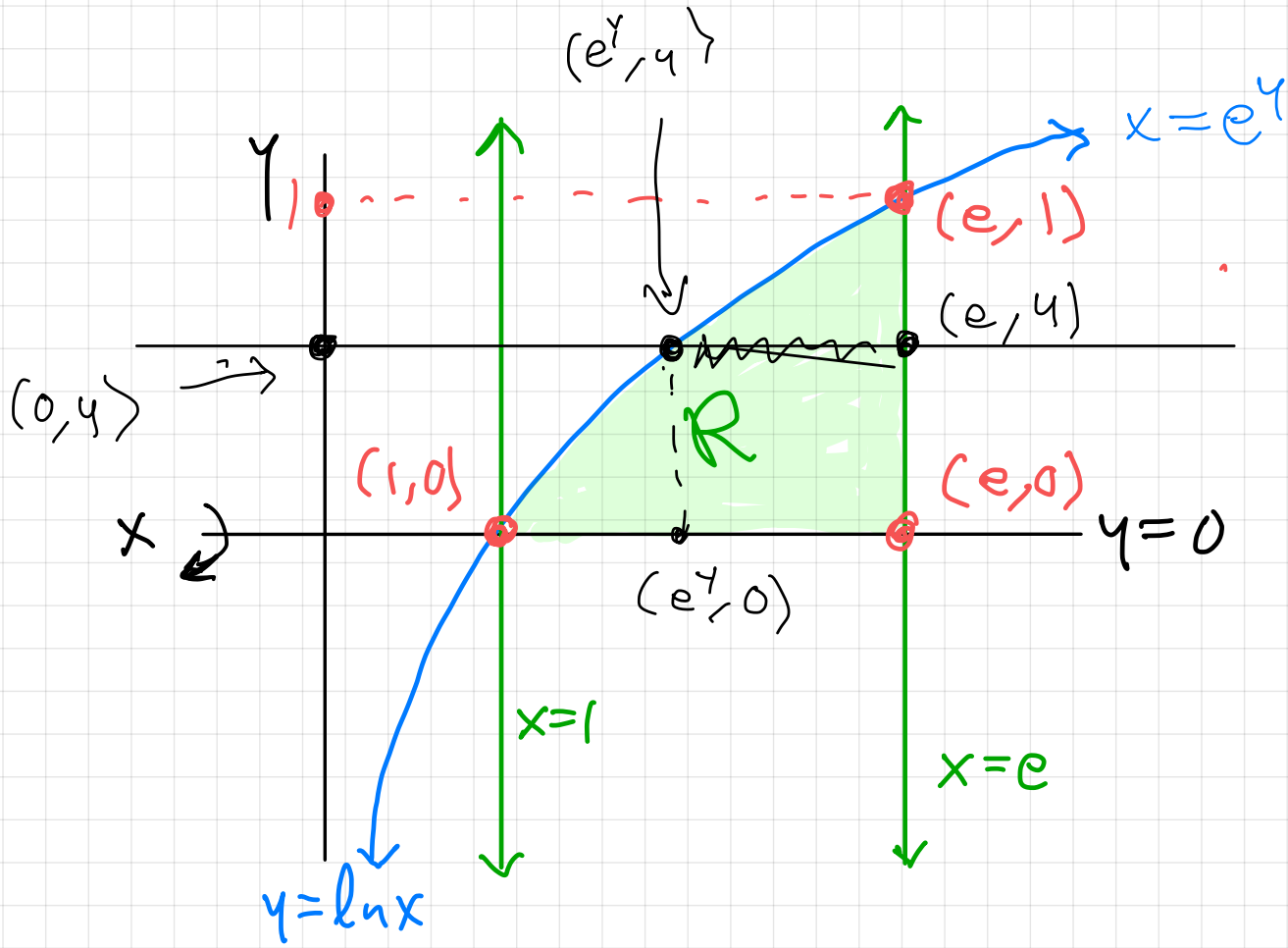

For (c) and (e): The horizontal slice of R thru $(0, y)$ is the segment

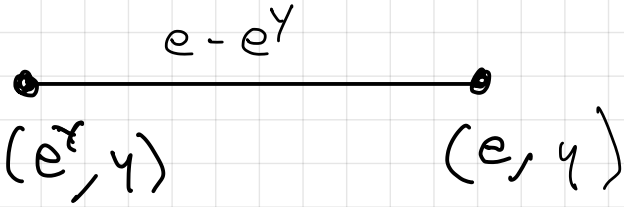

for $0 \le y \le 1$.

(c) $\text{Area}(R) = \int_0^1 e - e^y \, dy$

(e)

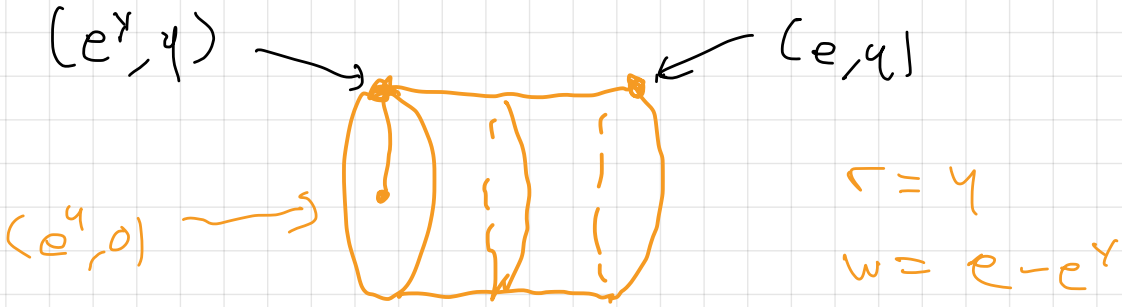

$\text{Volume}(S) = \int_0^1 2\pi y (e - e^y) \, dy$

PROBLEM 2. *(25 points)* Let $f(x) = x^2 e^x$.

(a) Find all of the critical numbers for $f(x)$.

(b) Determine the intervals on which $f(x)$ is increasing and decreasing.

(c) Give the coordinates for any points in the plane where $f(x)$ has a local extreme point and indicate which are maximums and which are minimums.

(d) Does $f(x)$ have an inverse function? To receive credit you must write a sentence or two which explains your answer.

(a) $f'(x) = 2xe^x + x^2 e^x = xe^x(x+2)$

(using the product rule).

$xe^x(x+2) = 0 \iff x(x+2) = 0 \iff x = 0$ or $x = -2$

(divide both sides by $e^x > 0$)

The critical numbers are $x = -2$ and $x = 0$.

(b)

	-2		0	
f inc		f dec		f inc
$f' > 0$		$f' < 0$		$f' > 0$

$f'(x) = xe^x(x+2)$

f is increasing on $(-\infty, -2)$ and $(0, \infty)$

f is decreasing on $(-2, 0)$

(c) f has a local min at $(0, f(0)) = (0, 0)$

f has a local max at $(-2, f(-2)) = (-2, 4e^{-2})$

(d)

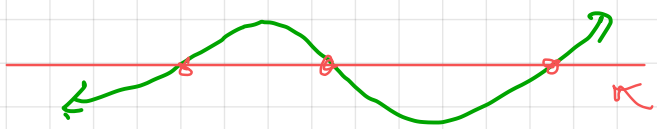

f does <u>not</u> have an inverse function because the graph of $y = f(x)$ does not satisfy HLP

← very rough sketch of $y = f(x)$

horizontal line

PROBLEM 3. *(25 points)* Determine the integrals

(a) $\displaystyle\int e^{2x+1}\,dx$

(b) $\displaystyle\int \frac{1}{2x+1}\,dx$

(c) $\displaystyle\int \frac{(\ln(x))^3}{x}\,dx$

(d) $\displaystyle\int_0^{\pi/2} \cos(x)\exp(\sin(x))\,dx$

(a) $\displaystyle\int e^{2x+1}\,dx = \frac{1}{2}\int e^{2x+1}\,2\,dx = \frac{1}{2}\int e^u\,du$

$= \frac{1}{2}e^u + C = \frac{1}{2}e^{2x+1} + C$

substitute

$\begin{cases} u = 2x+1 \\ du = 2x\,dx \end{cases}$

(b) $\displaystyle\int \frac{1}{2x+1}\,dx = \frac{1}{2}\int \frac{1}{2x+1}\,2\,dx = \frac{1}{2}\int \frac{1}{u}\,du = \frac{1}{2}\ln|u| + C$

$= \frac{1}{2}\ln|2x+1| + C$

(c) $\displaystyle\int \frac{(\ln x)^3}{x}\,dx = \int u^3\,du = \frac{1}{4}u^4 + C$

$= \frac{1}{4}(\ln(x))^4 + C$

substitute

$\begin{cases} u = \ln(x) \\ du = \frac{1}{x}\,dx \end{cases}$

(d) $\displaystyle\int_0^{\pi/2} \exp(\sin x)\cos x\,dx$

$= \displaystyle\int_0^1 \exp(u)\,du = \int_0^1 e^u\,du$

$= e^u\Big|_{u=0}^{1} = e^1 - e^0 = e - 1$

substitute:

$\begin{cases} u = \sin x \\ du = \cos x\,dx \\ u(0) = 0 \\ u(\pi/2) = 1 \end{cases}$

Or write $\displaystyle\int_{x=0}^{\pi/2} e^u\,du$

PROBLEM 4. *(25 points)* Find the derivative $f'(x)$ for each function $f(x)$:

(a) $f(x) = e^{2x+1}$

(b) $f(x) = \dfrac{1}{2x+1}$

(c) $f(x) = \sin(x)\ln(x)$

(d) $f(x) = x^{\sin(x)}$

(a) $f'(x) = e^{2x+1} \frac{d}{dx}[2x+1] = 2e^{2x+1}$

(b) $f'(x) = \frac{d}{dx}\left[(2x+1)^{-1}\right] = (-1)(2x+1)^{-2} \frac{d}{dx}[2x+1]$

$= -2(2x+1)^{-2} = -2/(2x+1)^2$

(c) $f'(x) = \cos(x)\ln(x) + \sin(x)\cdot\frac{1}{x}$

(d) $f(x) = \exp(\sin x \ln x) = e^{\sin(x)\ln(x)}$

$f'(x) = \exp(\sin x \ln x)\cdot\frac{d}{dx}[\sin x \ln x]$

$= x^{\sin(x)}\left(\cos x \ln x + \frac{\sin x}{x}\right)$

Or use <u>logarithmic differentiation</u>

$y = x^{\sin x}$

$\Rightarrow \ln(y) = \ln(x^{\sin x}) = \sin(x)\ln(x)$

$\Rightarrow \frac{1}{y}\frac{dy}{dx} = \frac{d}{dx}(\ln y) = \frac{d}{dx}(\sin x \ln x) = \cos x \ln x + \frac{\sin x}{x}$

$\Rightarrow \frac{dy}{dx} = y\left(\cos x \ln x + \frac{\sin x}{x}\right)$